
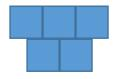
## Pentominoes

These are Pentominoes:



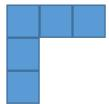
These are not Pentominoes:







Are the Pentominoes below the same? Explain your thinking.



What is a Pentomino? How would you describe it to somebody else?

Use the paper below to draw Pentominoes. Did you discover all of them?

Hint: There are more than ten Pentominoes, but less than fifteen.